2024 AMC 8

Try this exam as a timed Mock Exam on the
ZIML Practice Page (click here)

View answers and concepts tested in our
2024 AMC 8 Blog Post (click here)

The problems in the AMC-Series Contests are copyrighted by American Mathematics Competitions at Mathematical Association of America (www.maa.org).

Question 1

Not yet answered

Points out of 6

What is the ones digit of

$$222,222 - 22,222 - 2,222 - 222 - 22 - 2?$$

$\textbf{(A)}\ 0 \qquad \textbf{(B)}\ 2 \qquad \textbf{(C)}\ 4 \qquad \textbf{(D)}\ 6 \qquad \textbf{(E)}\ 8$

Select one:

- A
- B
- C
- D
- E

Question 2

Not yet answered

Points out of 6

What is the value of this expression in decimal form?

$$\frac{44}{11} + \frac{110}{44} + \frac{44}{1100}$$

$\textbf{(A)}\ 6.4 \qquad \textbf{(B)}\ 6.504 \qquad \textbf{(C)}\ 6.54 \qquad \textbf{(D)}\ 6.9 \qquad \textbf{(E)}\ 6.94$

Select one:

- A
- B
- C
- D
- E

Question 3

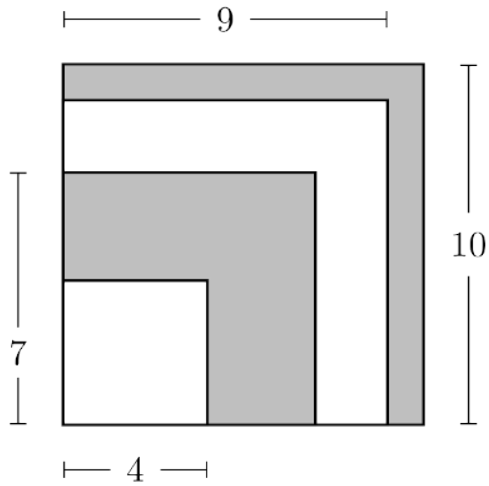

Not yet answered

Points out of 6

Four squares of side length 4, 7, 9, and 10 are arranged in increasing size order so that their left edges and bottom edges align. The squares alternate in color white-gray-white-gray, respectively, as shown in the figure. What is the area of the visible gray region in square units?

$\textbf{(A)}\ 42 \qquad \textbf{(B)}\ 45 \qquad \textbf{(C)}\ 49 \qquad \textbf{(D)}\ 50 \qquad \textbf{(E)}\ 52$

Select one:

- A
- B
- C
- D
- E

Question 4

Not yet answered

Points out of 6

When Yunji added all the integers from 1 to 9, she mistakenly left out a number. Her incorrect sum turned out to be a square number. What number did Yunji leave out?

$\textbf{(A)}\ 5 \qquad \textbf{(B)}\ 6 \qquad \textbf{(C)}\ 7 \qquad \textbf{(D)}\ 8 \qquad \textbf{(E)}\ 9$

Select one:

- A
- B
- C
- D
- E

Question 5

Not yet answered

Points out of 6

Aaliyah rolls two standard 6-sided dice. She notices that the product of the two numbers rolled is a multiple of 6. Which of the following integers cannot be the sum of the two numbers?

$\textbf{(A)}\ 5 \qquad \textbf{(B)}\ 6 \qquad \textbf{(C)}\ 7 \qquad \textbf{(D)}\ 8 \qquad \textbf{(E)}\ 9$

Select one:

- A
- B
- C
- D
- E

Question 6

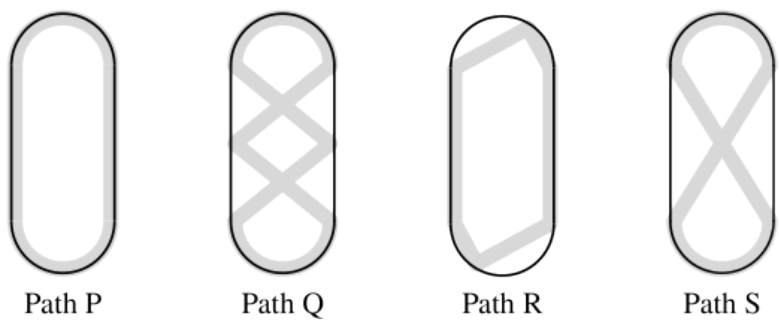

Not yet answered

Points out of 6

Sergai skated around an ice rink, gliding along different paths. The gray lines in the figures below show four of the paths labeled P, Q, R, and S. What is the sorted order of the four paths from shortest to longest?

$\textbf{(A)}\ P, Q, R, S \qquad \textbf{(B)}\ P, R, S, Q \qquad \textbf{(C)}\ Q, S, P, R$
$\textbf{(D)}\ R, P, S, Q \qquad \textbf{(E)}\ R, S, P, Q$

Select one:

- A
- B
- C
- D
- E

Question 7

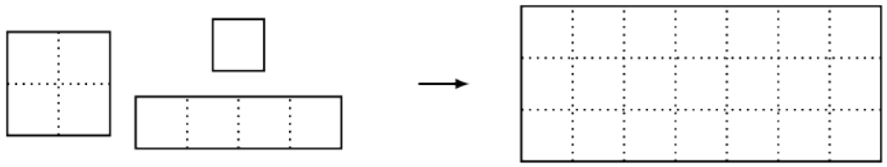

Not yet answered

Points out of 6

A 3×7 rectangle is covered without overlap by 3 shapes of tiles: 2×2, 1×4, and 1×1, shown below. What is the minimum possible number of 1×1 tiles used?

$\textbf{(A)}\ 1 \qquad \textbf{(B)}\ 2 \qquad \textbf{(C)}\ 3 \qquad \textbf{(D)}\ 4 \qquad \textbf{(E)}\ 5$

Select one:

- A
- B
- C
- D
- E

Question 8

Not yet answered

Points out of 6

On Monday Taye has $2. Every day, he either gains $3 or doubles the amount of money he had on the previous day. How many different dollar amounts could Taye have on Thursday, 3 days later?

$\textbf{(A)}\ 3 \qquad \textbf{(B)}\ 4 \qquad \textbf{(C)}\ 5 \qquad \textbf{(D)}\ 6 \qquad \textbf{(E)}\ 7$

Select one:

- A
- B
- C
- D
- E

Question 9

Not yet answered

Points out of 6

All the marbles in Maria's collection are red, green, or blue. Maria has half as many red marbles as green marbles and twice as many blue marbles as green marbles. Which of the following could be the total number of marbles in Maria's collection?

$\textbf{(A)}\ 24 \qquad \textbf{(B)}\ 25 \qquad \textbf{(C)}\ 26 \qquad \textbf{(D)}\ 27 \qquad \textbf{(E)}\ 28$

Select one:

- A
- B
- C
- D
- E

Question 10

Not yet answered

Points out of 6

In January 1980 the Mauna Loa Observatory recorded carbon dioxide (CO_2) levels of 338 ppm (parts per million). Over the years the average CO_2 reading has increased by about 1.515 ppm each year. What is the expected CO_2 level in ppm in January 2030? Round your answer to the nearest integer.

$\textbf{(A)}\ 399 \qquad \textbf{(B)}\ 414 \qquad \textbf{(C)}\ 420 \qquad \textbf{(D)}\ 444 \qquad \textbf{(E)}\ 459$

Select one:

- A
- B
- C
- D
- E

Question 11

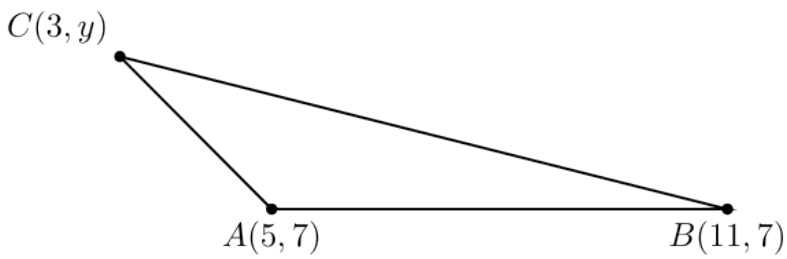

Not yet answered

Points out of 6

The coordinates of $\triangle ABC$ are $A(5,7)$, $B(11,7)$, and $C(3,y)$, with $y > 7$. The area of $\triangle ABC$ is 12. What is the value of y?

$\textbf{(A)}\ 8 \qquad \textbf{(B)}\ 9 \qquad \textbf{(C)}\ 10 \qquad \textbf{(D)}\ 11 \qquad \textbf{(E)}\ 12$

Select one:

- A
- B
- C
- D
- E

Question 12

Not yet answered

Points out of 6

Rohan keeps a total of 90 guppies in 4 fish tanks.

- There is 1 more guppy in the 2nd tank than in the 1st tank.
- There are 2 more guppies in the 3rd tank than in the 2nd tank.
- There are 3 more guppies in the 4th tank than in the 3rd tank.

How many guppies are in the 4th tank?

$\textbf{(A)}\ 20 \qquad \textbf{(B)}\ 21 \qquad \textbf{(C)}\ 23 \qquad \textbf{(D)}\ 24 \qquad \textbf{(E)}\ 26$

Select one:

- A
- B
- C
- D
- E

Question 13

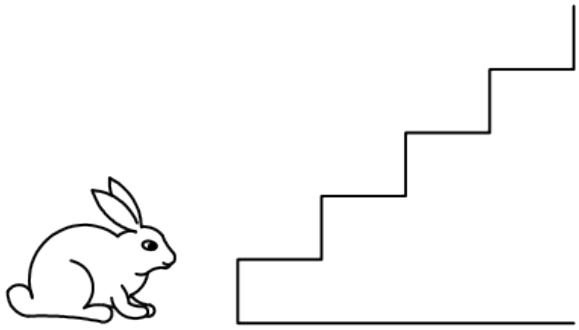

Not yet answered

Points out of 6

Buzz Bunny is hopping up and down a set of stairs, one step at a time. In how many ways can Buzz start on the ground, make a sequence of 6 hops, and end up back on the ground? (For example, one sequence of hops is up-up-down-down-up-down.)

$\textbf{(A)}\ 4 \qquad \textbf{(B)}\ 5 \qquad \textbf{(C)}\ 6 \qquad \textbf{(D)}\ 8 \qquad \textbf{(E)}\ 12$

Select one:

- A
- B
- C
- D
- E

Question 14

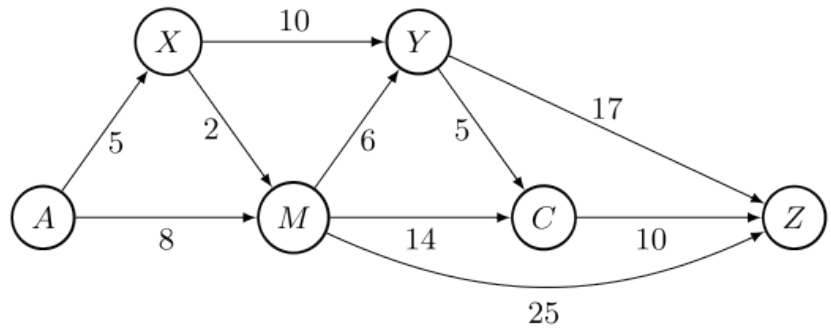

Not yet answered

Points out of 6

The one-way routes connecting towns A, M, C, X, Y, and Z are shown in the figure below (not drawn to scale).The distances in kilometers along each route are marked. Traveling along these routes, what is the shortest distance from A to Z in kilometers?

$\textbf{(A)}\ 28 \qquad \textbf{(B)}\ 29 \qquad \textbf{(C)}\ 30 \qquad \textbf{(D)}\ 31 \qquad \textbf{(E)}\ 32$

Select one:

- A
- B
- C
- D
- E

Question 15

Not yet answered

Points out of 6

Let the letters F,L,Y,B,U,G represent distinct digits. Suppose $\underline{F}\,\underline{L}\,\underline{Y}\,\underline{F}\,\underline{L}\,\underline{Y}$ is the greatest number that satisfies the equation

$$8 \cdot \underline{F}\,\underline{L}\,\underline{Y}\,\underline{F}\,\underline{L}\,\underline{Y} = \underline{B}\,\underline{U}\,\underline{G}\,\underline{B}\,\underline{U}\,\underline{G}.$$

What is the value of $\underline{F}\,\underline{L}\,\underline{Y} + \underline{B}\,\underline{U}\,\underline{G}$?

$\textbf{(A)}\ 1089 \qquad \textbf{(B)}\ 1098 \qquad \textbf{(C)}\ 1107 \qquad \textbf{(D)}\ 1116 \qquad \textbf{(E)}\ 1125$

Select one:

- A
- B
- C
- D
- E

Question 16

Not yet answered

Points out of 6

Minh enters the numbers 1 through 81 into the cells of a 9×9 grid in some order. She calculates the product of the numbers in each row and column. What is the least number of rows and columns that could have a product divisible by 3?

$\textbf{(A)}\ 8 \qquad \textbf{(B)}\ 9 \qquad \textbf{(C)}\ 10 \qquad \textbf{(D)}\ 11 \qquad \textbf{(E)}\ 12$

Select one:

- A
- B
- C
- D
- E

Question 17

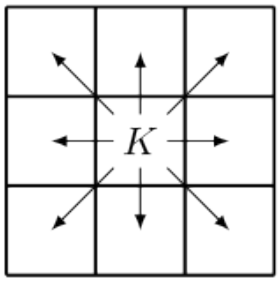

Not yet answered

Points out of 6

A chess king is said to attack all the squares one step away from it, horizontally, vertically, or diagonally. For instance, a king on the center square of a 3 x 3 grid attacks all 8 other squares, as shown below. Suppose a white king and a black king are placed on different squares of a 3 x 3 grid so that they do not attack each other. In how many ways can this be done?

$\textbf{(A)}\ 20 \qquad \textbf{(B)}\ 24 \qquad \textbf{(C)}\ 27 \qquad \textbf{(D)}\ 28 \qquad \textbf{(E)}\ 32$

Select one:

- A
- B
- C
- D
- E

Question 18

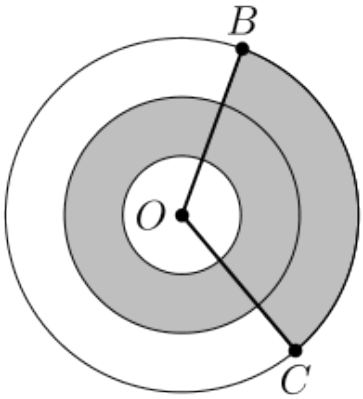

Not yet answered

Points out of 6

Three concentric circles centered at O have radii of 1, 2, and 3. Points B and C lie on the largest circle. The region between the two smaller circles is shaded, as is the portion of the region between the two larger circles bounded by central angle BOC, as shown in the figure below. Suppose the shaded and unshaded regions are equal in area. What is the measure of $\angle BOC$ in degrees?

$\textbf{(A)}\ 108 \qquad \textbf{(B)}\ 120 \qquad \textbf{(C)}\ 135 \qquad \textbf{(D)}\ 144 \qquad \textbf{(E)}\ 150$

Select one:

- A
- B
- C
- D
- E

Question 19

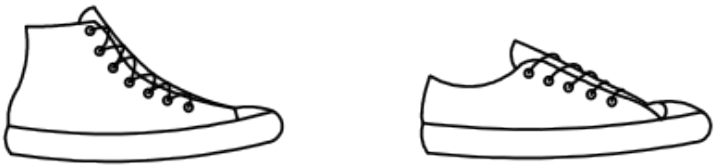

Not yet answered

Points out of 6

Jordan owns 15 pairs of sneakers. Three fifths of the pairs are red and the rest are white. Two thirds of the pairs are high-top and the rest are low-top. The red high-top sneakers make up a fraction of the collection. What is the least possible value of this fraction?

$\textbf{(A)}\ 0 \qquad \textbf{(B)}\ \frac{1}{5} \qquad \textbf{(C)}\ \frac{4}{15} \qquad \textbf{(D)}\ \frac{1}{3} \qquad \textbf{(E)}\ \frac{2}{5}$

Select one:

- A
- B
- C
- D
- E

Question 20

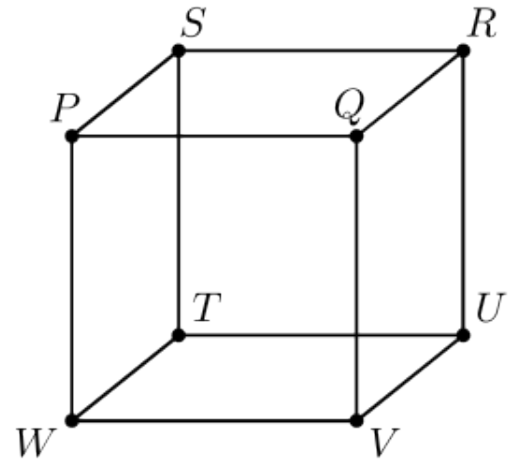

Not yet answered

Points out of 6

Any three vertices of the cube $PQRSTUVW$, shown in the figure below, can be connected to form a triangle. (For example, vertices P, Q, and R can be connected to form isosceles $\triangle PQR$.) How many of these triangles are equilateral and contain P as a vertex?

$\textbf{(A)}\ 0 \qquad \textbf{(B)}\ 1 \qquad \textbf{(C)}\ 2 \qquad \textbf{(D)}\ 3 \qquad \textbf{(E)}\ 6$

Select one:

- A
- B
- C
- D
- E

Question 21

Not yet answered

Points out of 6

A group of frogs (called an *army*) is living in a tree. A frog turns green when in the shade and turns yellow when in the sun. Initially, the ratio of green to yellow frogs was $3:1$. Then 3 green frogs moved to the sunny side and 5 yellow frogs moved to the shady side. Now the ratio is $4:1$. What is the difference between the number of green frogs and the number of yellow frogs now?

$\textbf{(A)}\ 10 \qquad \textbf{(B)}\ 12 \qquad \textbf{(C)}\ 16 \qquad \textbf{(D)}\ 20 \qquad \textbf{(E)}\ 24$

Select one:

- A
- B
- C
- D
- E

Question 22

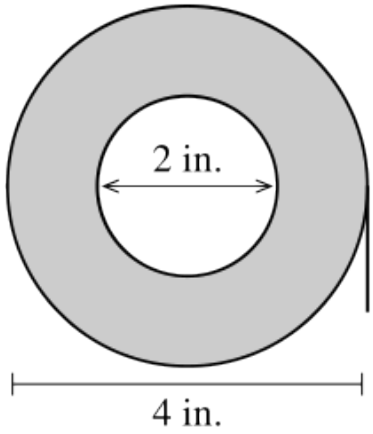

Not yet answered

Points out of 6

A roll of tape is 4 inches in diameter and is wrapped around a ring that is 2 inches in diameter. A cross section of the tape is shown in the figure below. The tape is 0.015 inches thick. If the tape is completely unrolled, approximately how long would it be? Round your answer to the nearest 100 inches.

$\textbf{(A)}\ 300 \qquad \textbf{(B)}\ 600 \qquad \textbf{(C)}\ 1200 \qquad \textbf{(D)}\ 1500 \qquad \textbf{(E)}\ 1800$

Select one:

- A
- B
- C
- D
- E

Question 23

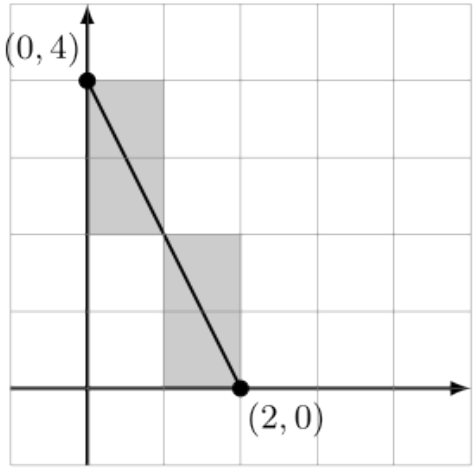

Not yet answered

Points out of 6

Rodrigo has a very large sheet of graph paper. First he draws a line segment connecting point $(0, 4)$ to point $(2, 0)$ and colors the 4 cells whose interiors intersect the segment, as shown below. Next Rodrigo draws a line segment connecting point $(2000, 3000)$ to point $(5000, 8000)$. How many cells will he color this time?

$\textbf{(A)}\ 6000 \qquad \textbf{(B)}\ 6500 \qquad \textbf{(C)}\ 7000 \qquad \textbf{(D)}\ 7500 \qquad \textbf{(E)}\ 8000$

Select one:

- A
- B
- C
- D
- E

Question 24

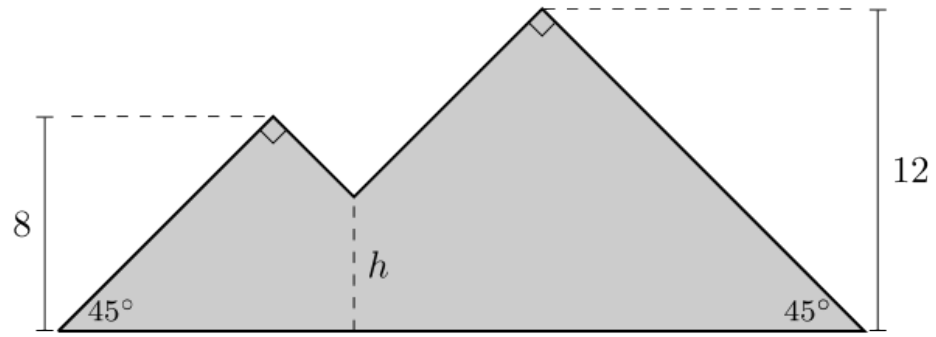

Not yet answered

Points out of 6

Jean has made a piece of stained glass art in the shape of two mountains, as shown in the figure below. One mountain peak is 8 feet high while the other peak is 12 feet high. Each peak forms a 90° angle, and the straight sides form a 45° angle with the ground. The artwork has an area of 183 square feet. The sides of the mountain meet at an intersection point near the center of the artwork, h feet above the ground. What is the value of h?

$\textbf{(A)}\ 4 \qquad \textbf{(B)}\ 5 \qquad \textbf{(C)}\ 4\sqrt{2} \qquad \textbf{(D)}\ 5\sqrt{2} \qquad \textbf{(E)}\ 6$

Select one:

- A
- B
- C
- D
- E

Question 25

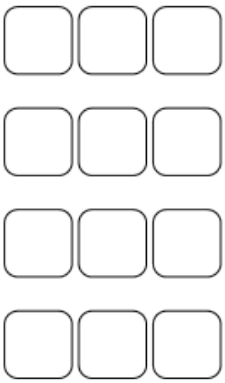

Not yet answered

Points out of 6

A small airplane has 4 rows of seats with 3 seats in each row. Eight passengers have boarded the plane and are distributed randomly among the seats. A married couple is next to board. What is the probability there will be 2 adjacent seats in the same row for the couple?

$\textbf{(A)}\ \frac{8}{15} \qquad \textbf{(B)}\ \frac{32}{55} \qquad \textbf{(C)}\ \frac{20}{33} \qquad \textbf{(D)}\ \frac{34}{55} \qquad \textbf{(E)}\ \frac{8}{11}$

Select one:

- A
- B
- C
- D
- E